Elements, Compounds, and Mixtures

Classify each of the pictures below by placing the correct label in the blanks below:

A= Element
B= Compound
C= Mixture of elements
D= Mixture of compounds
E= Mixture of elements and compounds

Each circle represents an atom and each different color represents a different kind of atom. If two atoms are touching then they are bonded together.

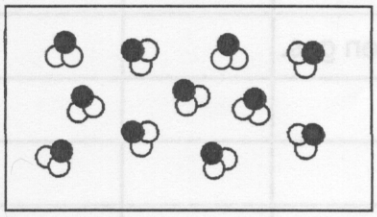

1) _____

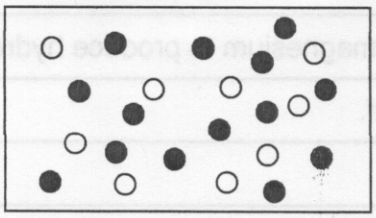

2) _____

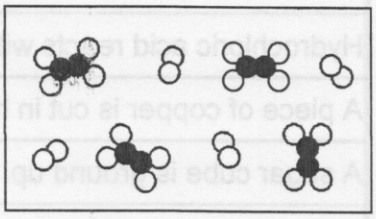

3) _____

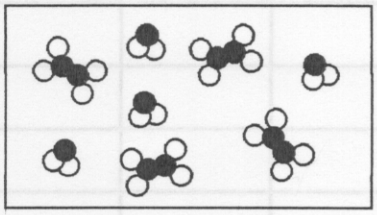

4) _____

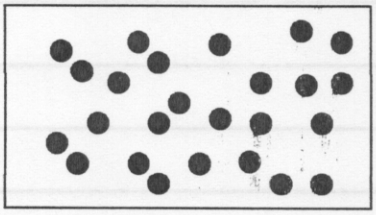

5) _____

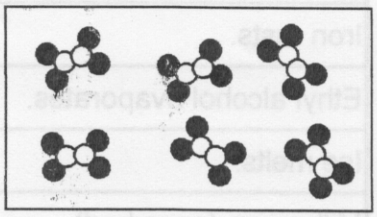

6) _____

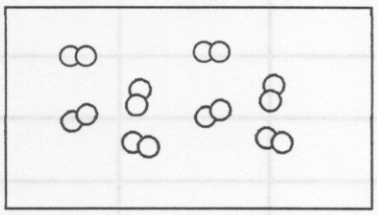

7) _____

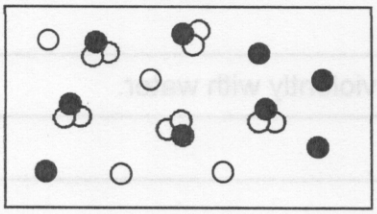

8) _____

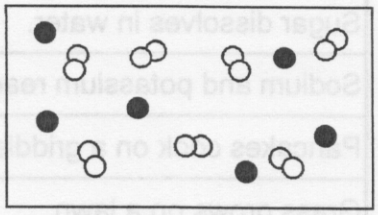

9) _____

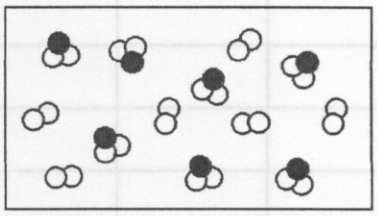

10) _____

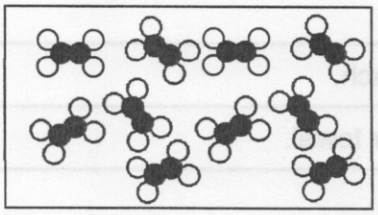

11) _____

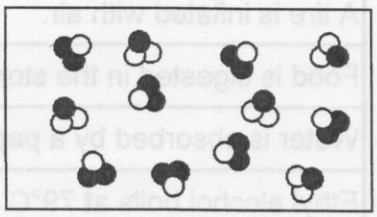

12) _____

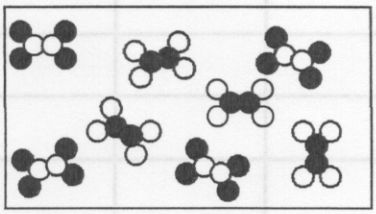

13) _____

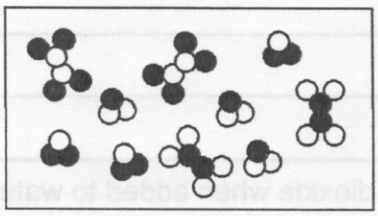

14) _____

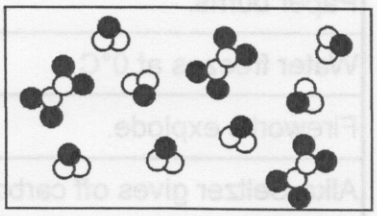

15) _____